Dinosaur Subtraction

Write the answers in the circles.

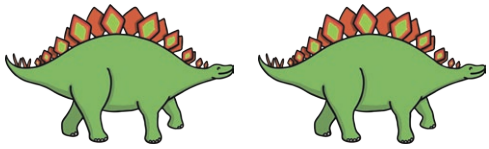

- 1 = ◯

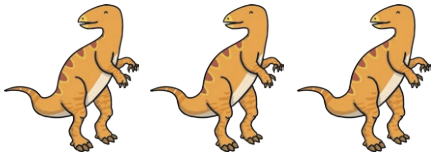

- 2 = ◯

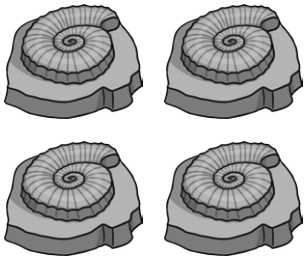

- 1 = ◯

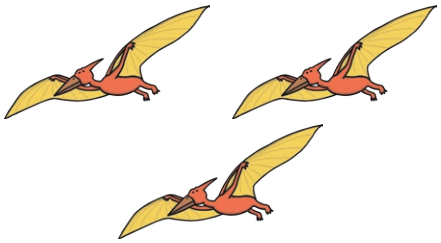

- 1 = ◯

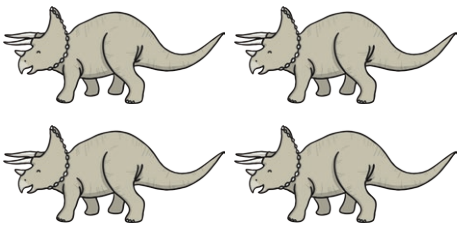

- 3 = ◯

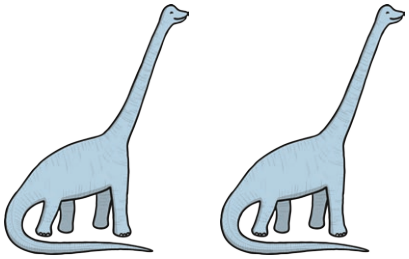

- 2 = ◯

Dinosaur Subtraction **Answers**

Write the answers in the circles.

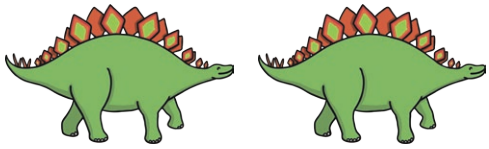

- 1 = 1

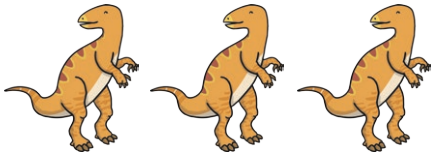

- 2 = 1

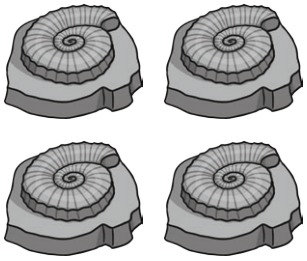

- 1 = 3

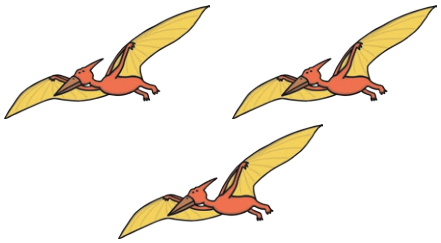

- 1 = 2

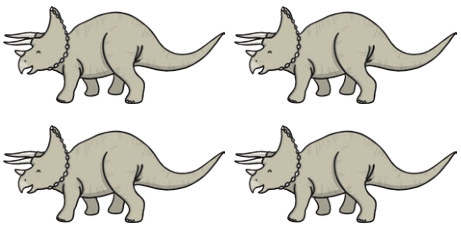

- 3 = 1

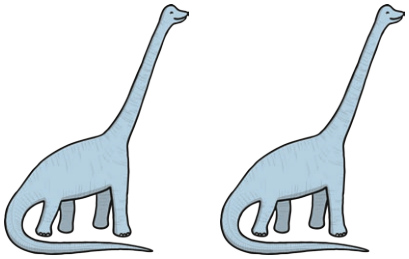

- 2 = 0