Unit Fractions

To recognise and use unit fractions of shapes and groups of objects.

1)

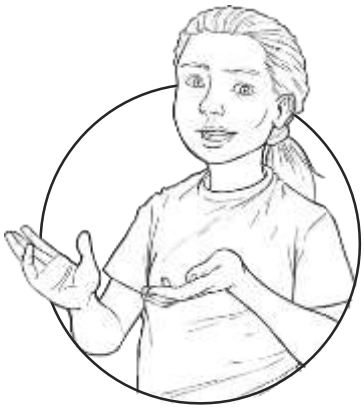

a) Draw a circle around the unit fractions.

$\frac{1}{10}$ $\frac{2}{7}$ $\frac{3}{4}$ $\frac{1}{9}$ $\frac{5}{6}$ $\frac{1}{3}$ $\frac{1}{7}$

b) How do you know that they are unit fractions?

_____

_____

2) Complete the sentences.

a) 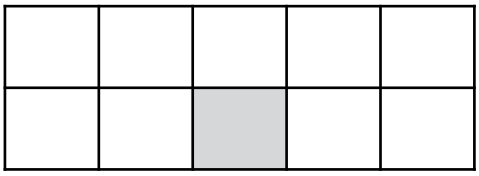

_____ out of _____ equal parts are shaded.

b) 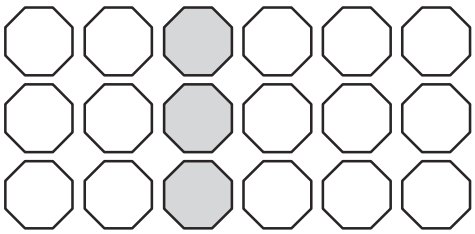

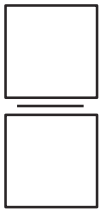

out of the equal parts are shaded.

3) Shade or circle the fraction shown.

a) 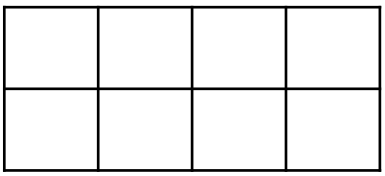 $\frac{1}{8}$

b) 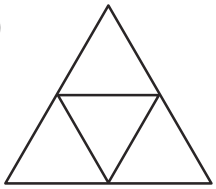 $\frac{1}{4}$

c) 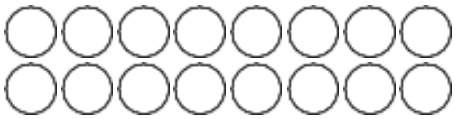 $\frac{1}{8}$

d) 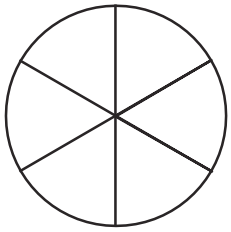 $\frac{1}{6}$

e) 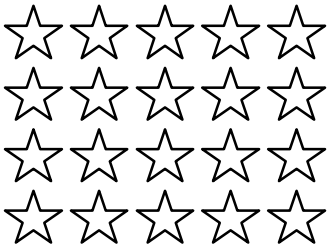 $\frac{1}{4}$

f) 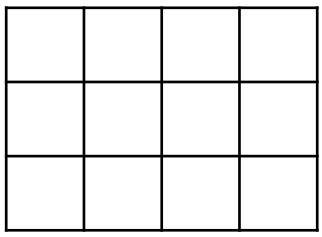 $\frac{1}{3}$

4) Complete the table.

Words	Number	Representation
one third	$\frac{1}{3}$	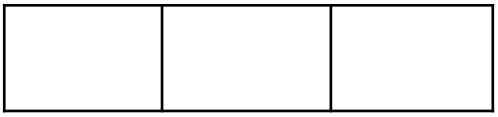
one quarter		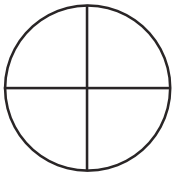
		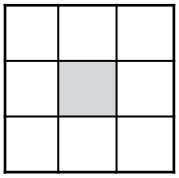
		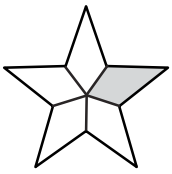