# Quadrilaterals

**1** Use the words to label the quadrilaterals.

rhombus | parallelogram | trapezium | rectangle | square

**a)**

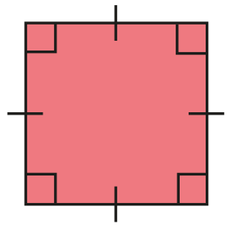

_____

**b)**

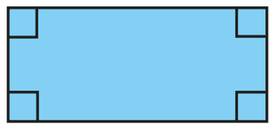

_____

**c)**

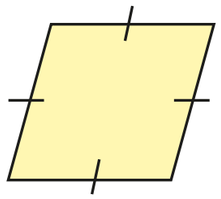

_____

**d)**

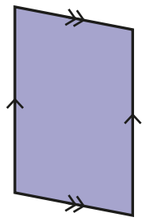

_____

**e)**

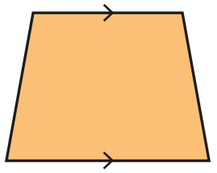

_____

How did you know which shape was which?

**2** Here are some quadrilaterals.

**A**

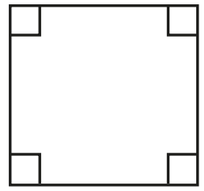

**B**

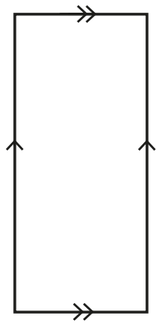

**C**

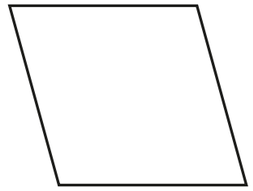

**D**

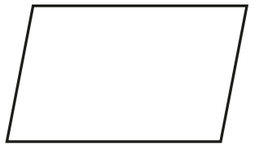

**E**

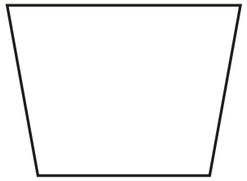

**a)** Mark any right angles on the shapes.
One shape has been done for you.

**b)** Mark any pairs of parallel lines.
One shape has been done for you.

**c)** Which shapes do not have any right angles?

_____

**d)** Which shapes have two pairs of parallel lines?

_____

**e)** Which shapes have four equal sides?

_____

Compare answers with a partner.

© White Rose Maths 2022

**3** Complete the table.

| Shape | Number of sides | Number of right angles | Number of pairs of parallel sides | Number of equal sides |
|---|---|---|---|---|
| 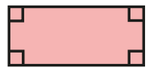 | 4 | 4 | 2 | 2 pairs |
| 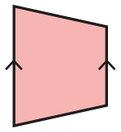 | | | | 2 |
| 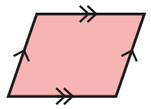 | | | | |
| 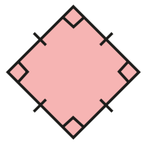 | | | | |
| 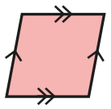 | | | | |
| 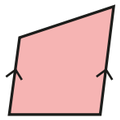 | | | | |

What is the same about all of the shapes?

What is different?

**4**

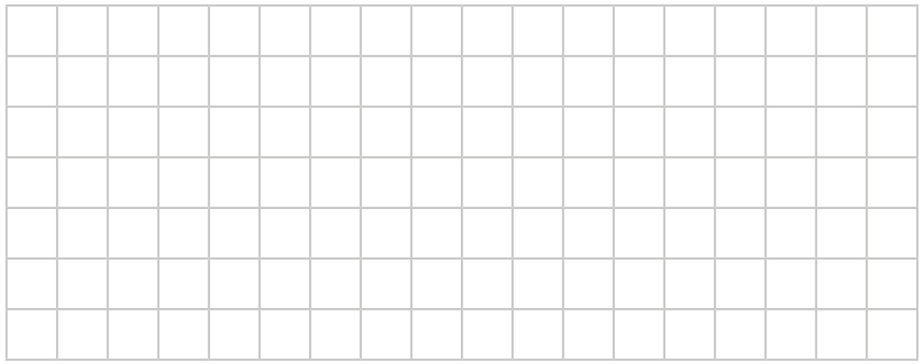

Draw the shapes on the grid.

- square
- trapezium
- parallelogram

**5**

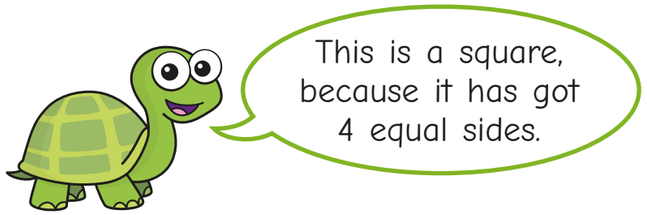


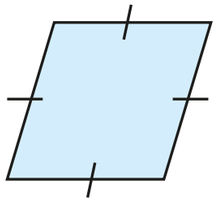

Do you agree with Tiny? _____

Explain your answer.

**6** Complete the table to describe a quadrilateral.

| My definition | Key characteristics |
|---|---|
| quadrilateral | |
| Example | Non-example |

© White Rose Maths 2022